7Ae/6 Pollination and fertilisation

1

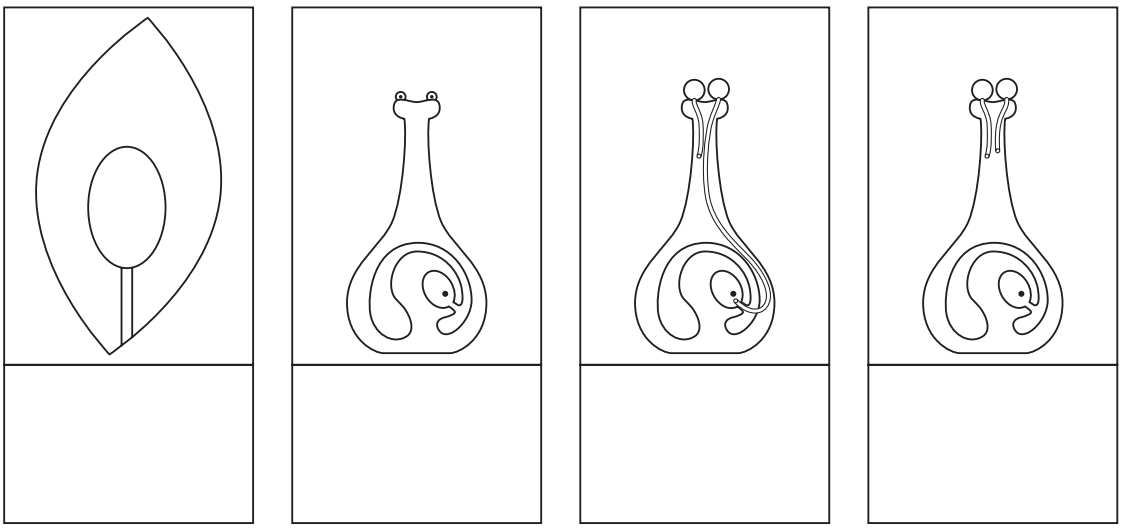

Look at the pictures below. Write numbers on the lines above each picture to show the correct order in which pollination and fertilisation happen.

_____ _____ _____ _____

The male nucleus from the pollen joins the nucleus in the egg cell. This is **fertilisation.**	An embryo forms. It is found inside a seed inside a fruit.	The pollen grain grows a pollen tube. It grows towards the egg cell.	The pollen grain lands on the stigma. This is **pollination.**

2 Draw lines from the 'label boxes' above to indicate what each picture shows.

3 On the diagrams label each of the following parts once.

egg cell fruit ovary pollen grain

pollen tube seed stigma style

S knowledge, literacy

© Pearson Education Limited 2002